AGrader LEARNING CENTRE
Discover the Ace in You

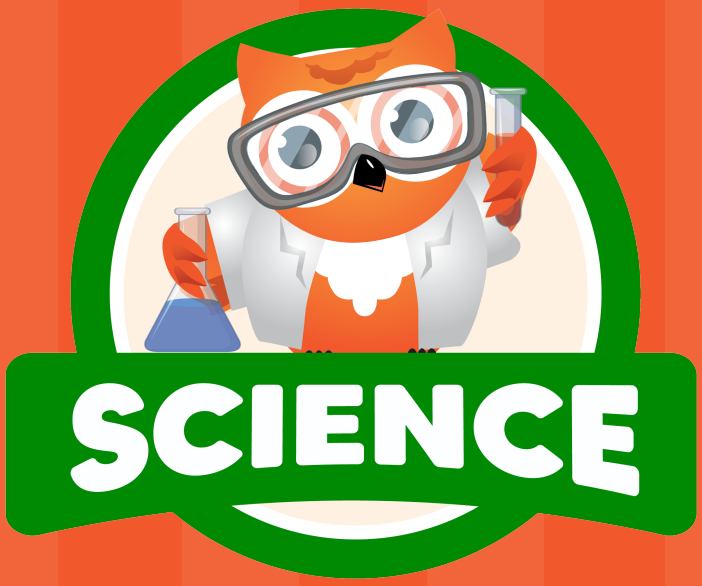

P4 Science EOY Revision

P5 SCIENCE

AGRADER LIVE
Boost Your Exam Confidence with AGrader

Booklet A: Multiple Questions

Choose the most suitable answer and write its number in the brackets.

1. Which one of the following can be attracted by a magnet?

   (1) Iron rod
   (2) Glass rod
   (3) Plastic rod
   (4) Wooden rod

( )

2.

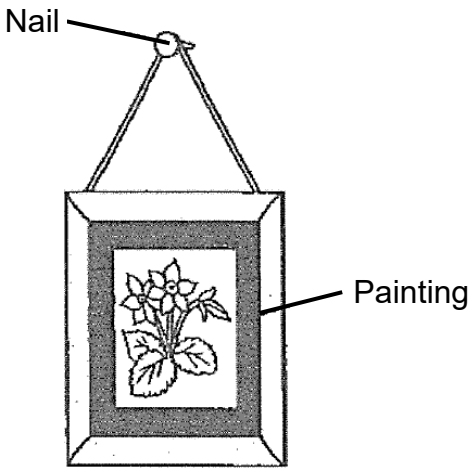

The diagram shows a painting hanging on a wall.

   Steel is used to make nails because it _____.

   (1) is shiny
   (2) is strong
   (3) is magnetic
   (4) sinks in water

( )

AGrader Learning Centre
Discover.the.Ace.in.You

3. Which animal has a pupa as a stage in its life cycle?

(1) frog
(2) beetle
(3) chicken
(4) grasshopper

( )

4.

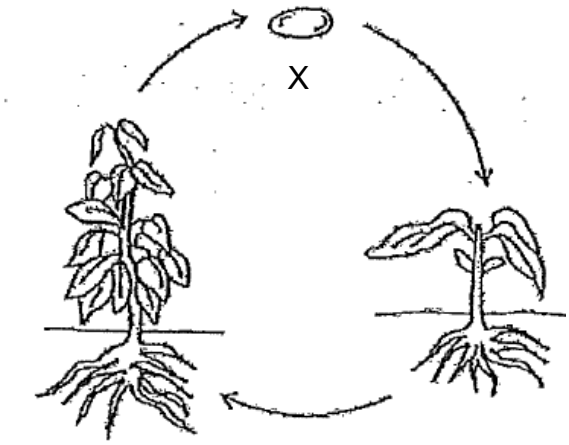

The diagram below shows the life cycle of a plant.

What is the stage marked “X”?
(5) egg
(6) seed
(7) seedling
(8) adult plant

( )

AGrader Learning Centre
Discover.the.Ace.in.You

Booklet B: Open Ended Questions

5. Study the classification diagram below.

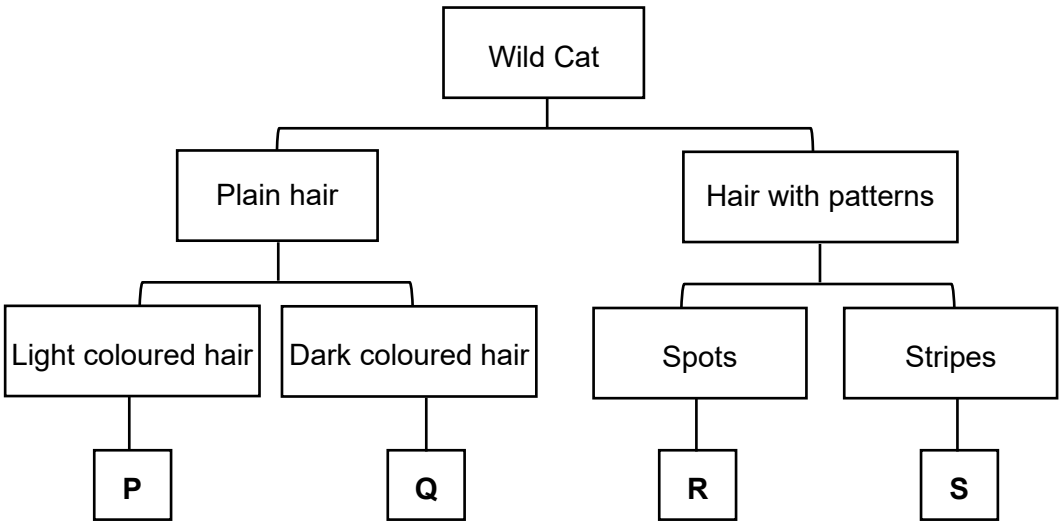

The diagram below shows a type of wild cat.

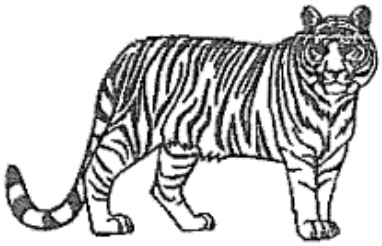

(a) Which animal, P, Q, R or S, represents the wild cat shown above? (1m)

_____

(b) Which animal group do wild cats belong to? Suggest 2 reasons for your answer. (1m)

_____

_____

(c) Based only on the information given in the classification diagram, state two similarities between animals Q and R. (1m)

Similarity 1:

_____

Similarity 2:

_____

AGrader Learning Centre
Discover.the.Ace.in.You

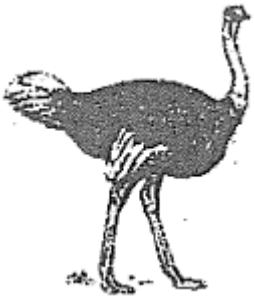

The diagram below shows animal W.

(d) State if animal W can be placed in the classification diagram given. Explain your answer. (1m)

_____

_____

6.

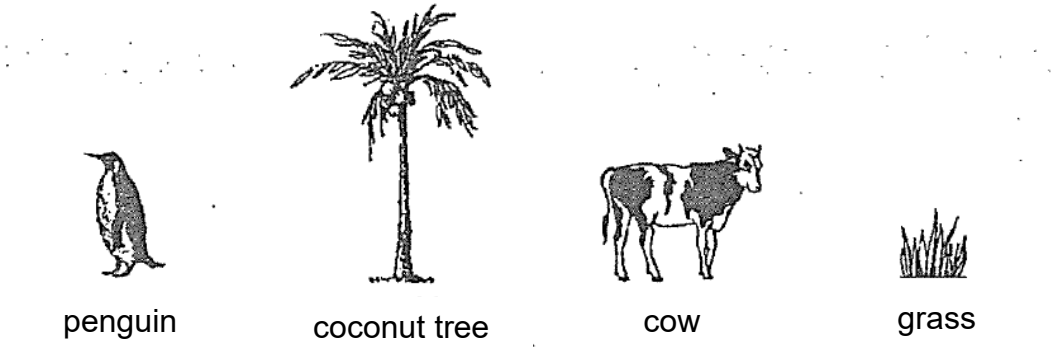

Classify the following living things into plants and animals. (2m)

Write the names of the living things in the box below.

Plants	Animals

AGrader Learning Centre
Discover.the.Ace.in.You